Count the picture and write the numbers

How many flowers ?

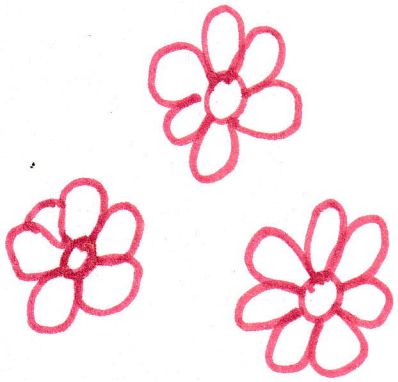

3

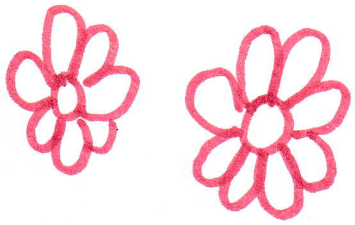

2

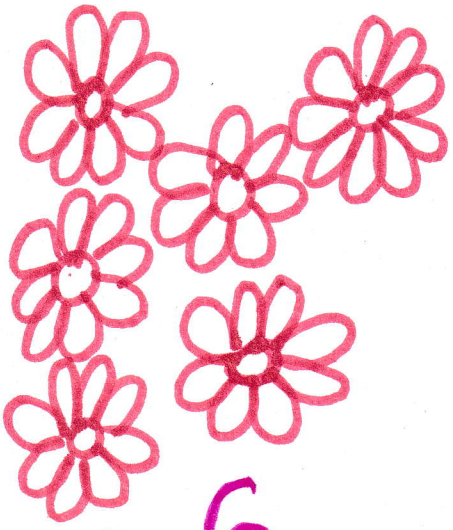

6

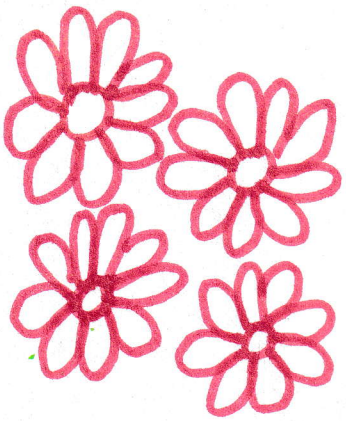

4

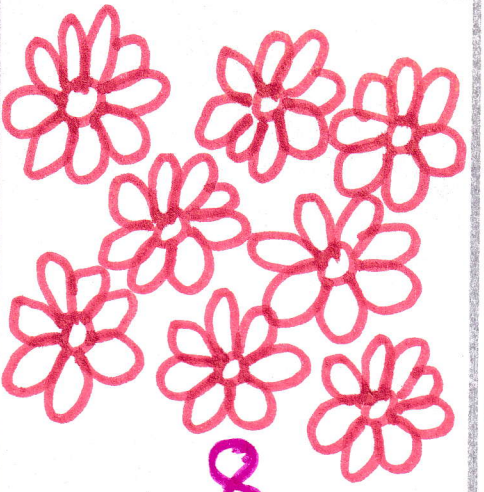

8

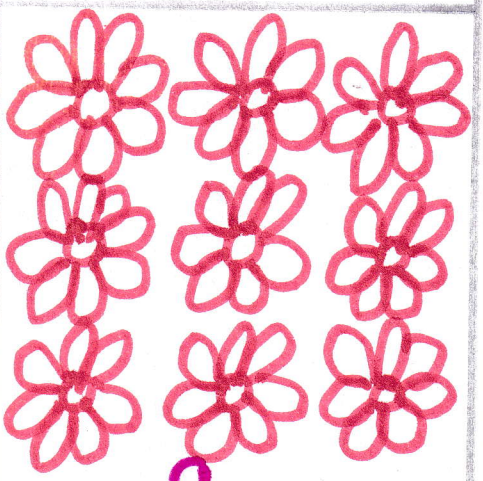

9

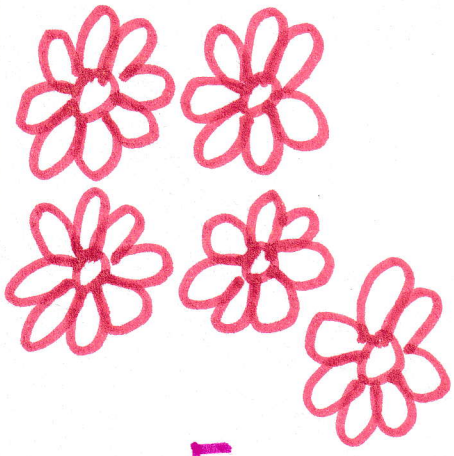

5

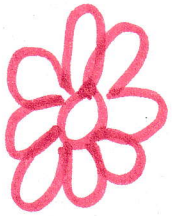

1

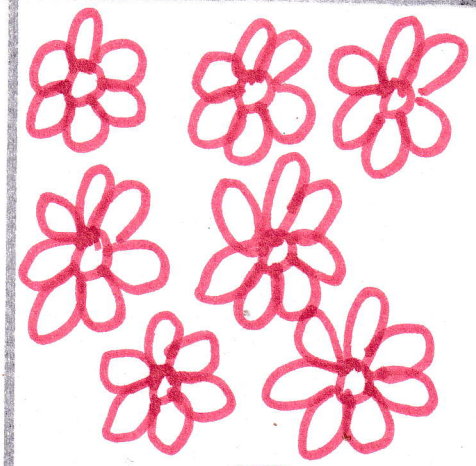

7